Decimal Squares

If each shaded square is worth 1, which decimal numbers are represented by the following illustrations?

1) 0.8

1) 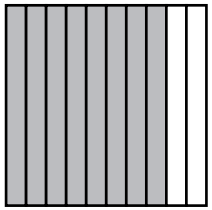

2) 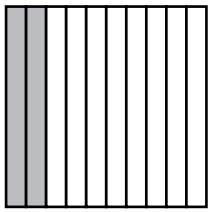

3) 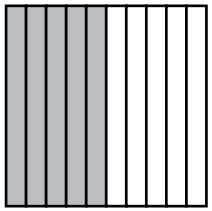

4) 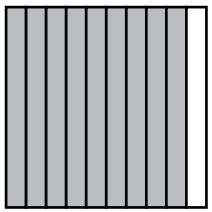

5) 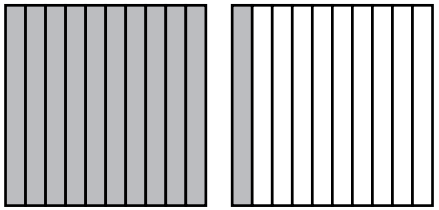

6) 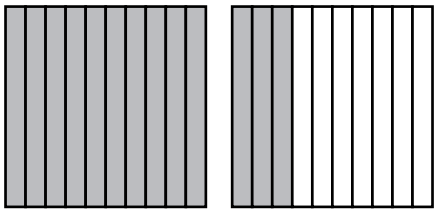

7) 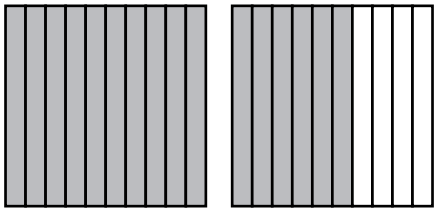

8) 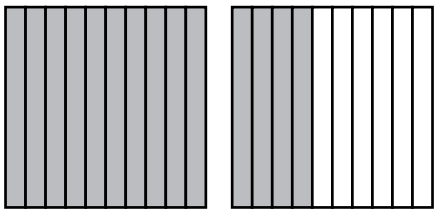

9) 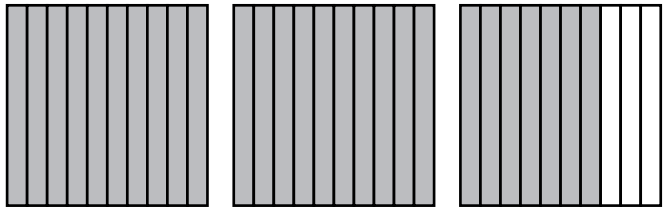

10) 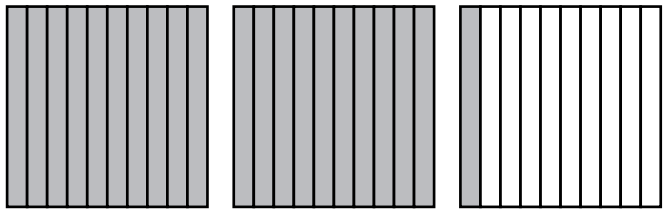

11) 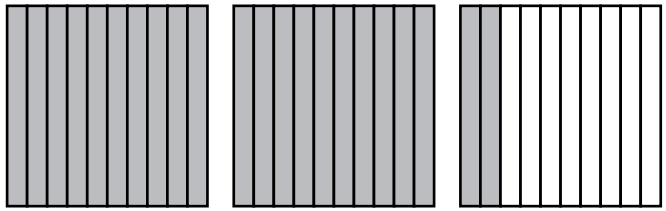

12) 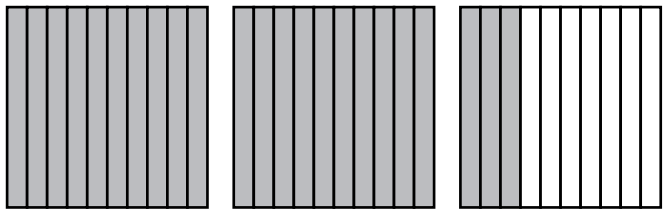